CONTENTS

Numbers 0 to 10 3-19
Ordinal Numbers, CountingBackward 20
Numbers 11 to 16 21-23
Numbers Just After and Just Before 24
Numbers 17 to 20 25-26
Counting by 2s, Betweenness 27
Numbers 10 to 48 28-30
Calendar, Ordering Numbers 31
Numbers 49 to 99 32-33
Counting by 5s and 10s 34
Money 35-40
Fractions 41-43
Time 44-49
Shapes 50-52
Patterns 53
Measurement 54-58
Addition Facts 59-60
Subtraction Facts 61-62
Review 63

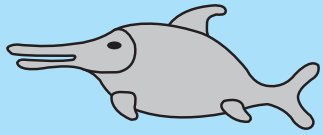

0 zero

1 one

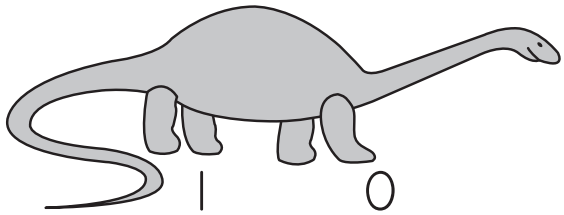

Circle how many.

0 1

1 0

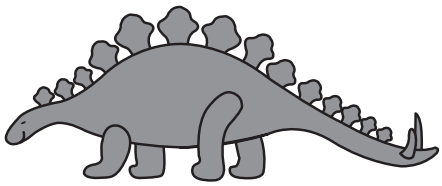

0 1

1 0

Write.

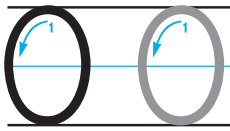

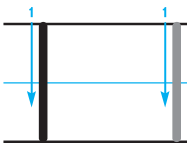

Write how many.

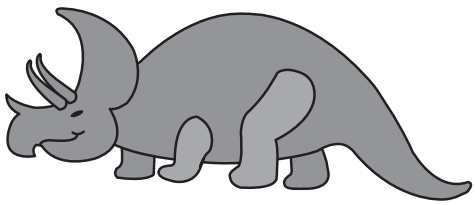

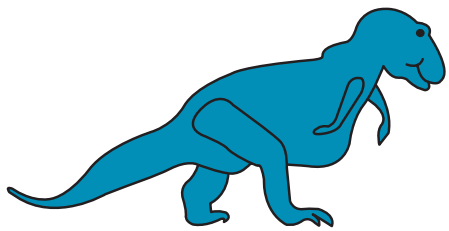

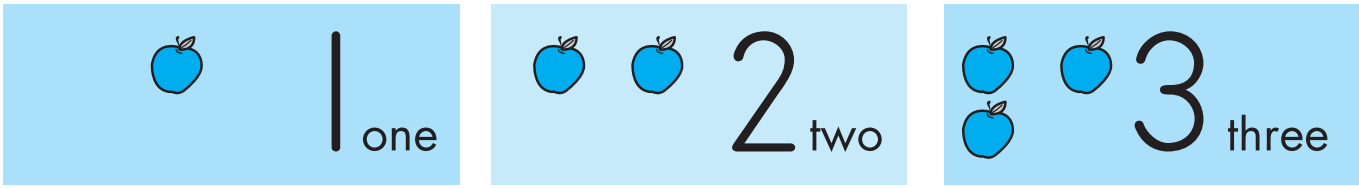

Color the groups with 2. Circle the groups with 3.

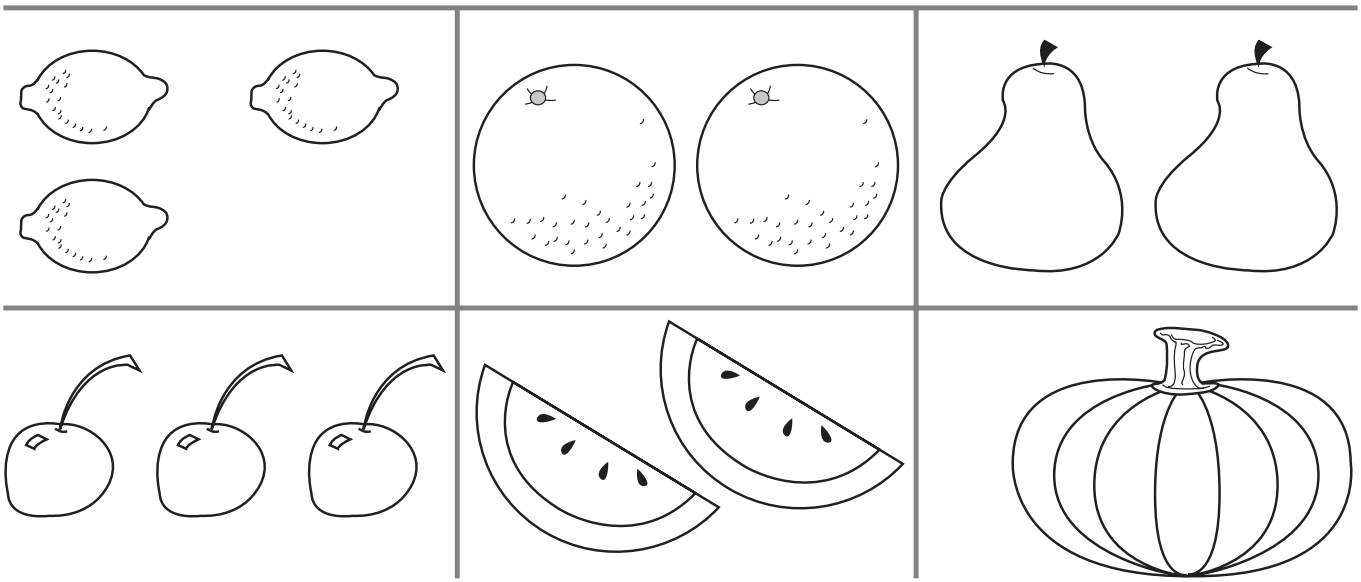

Draw apples to show how many.

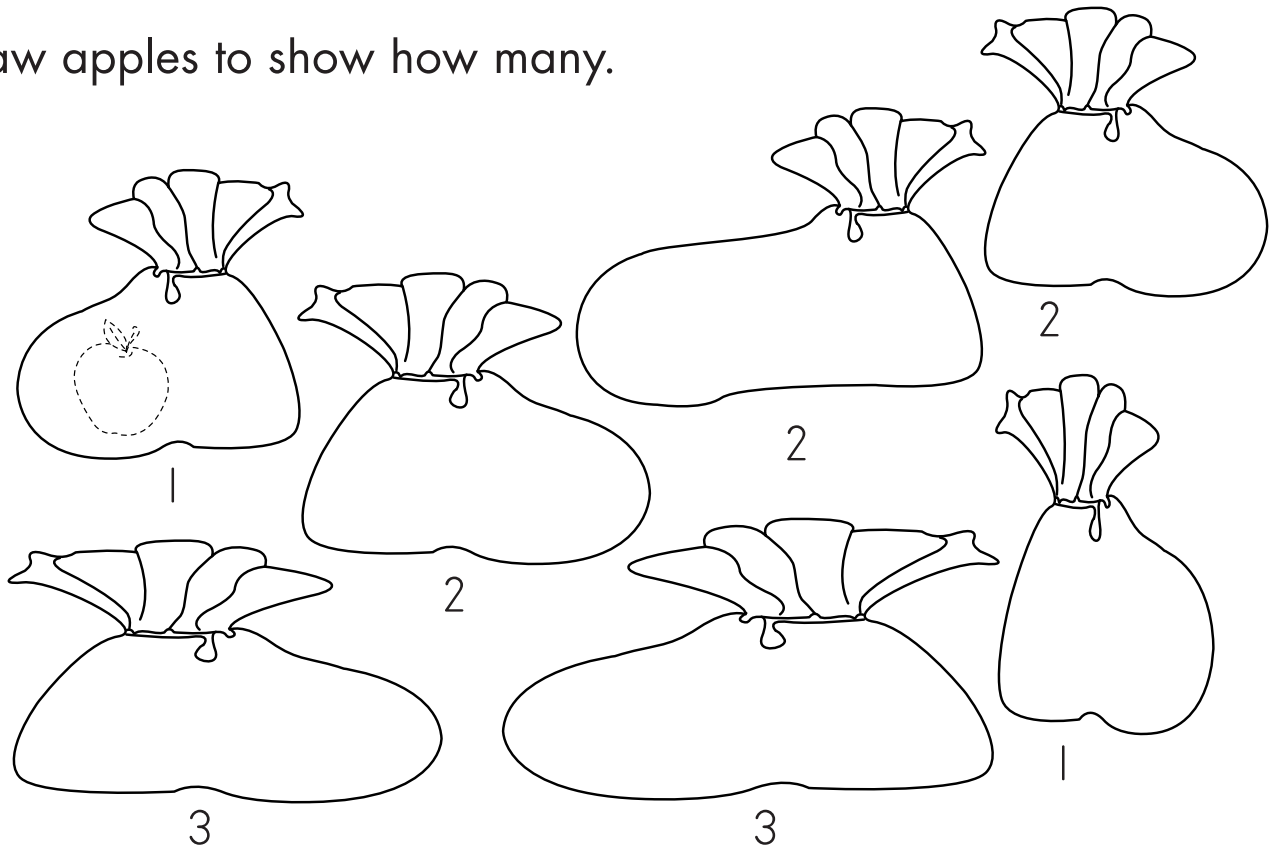

Circle how many.

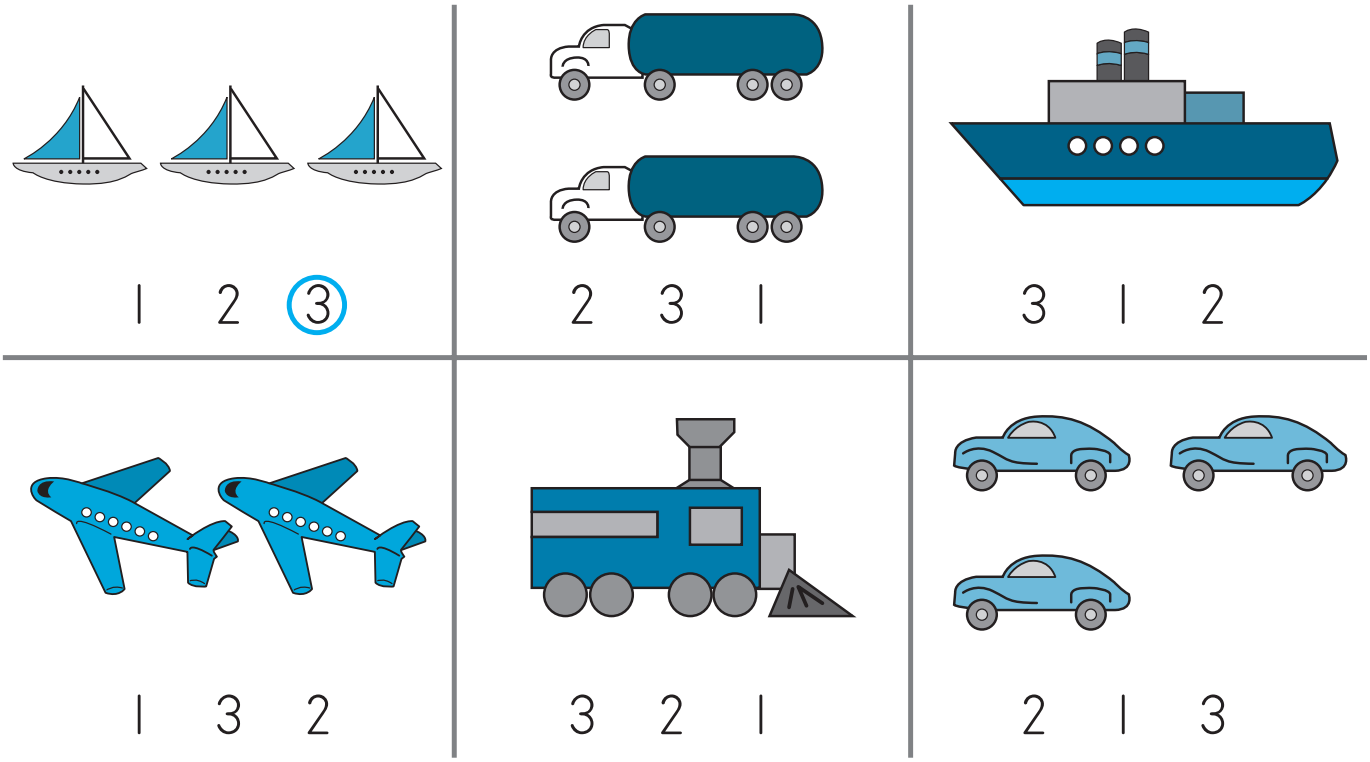

Write.

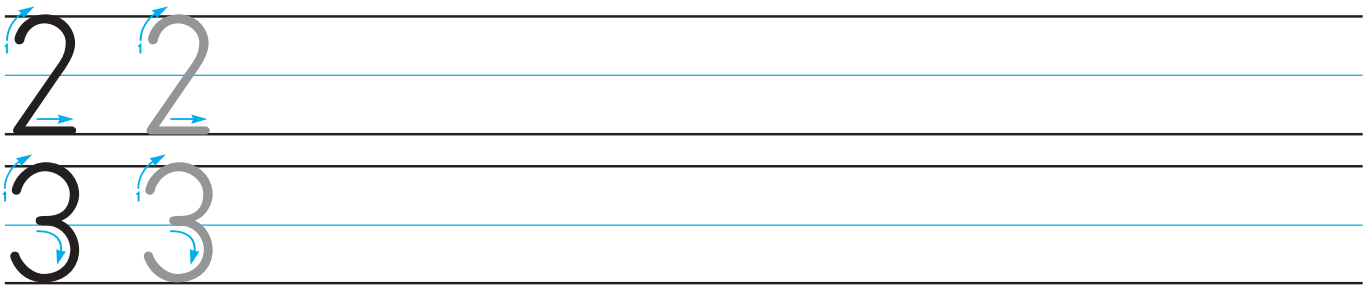

Write how many.

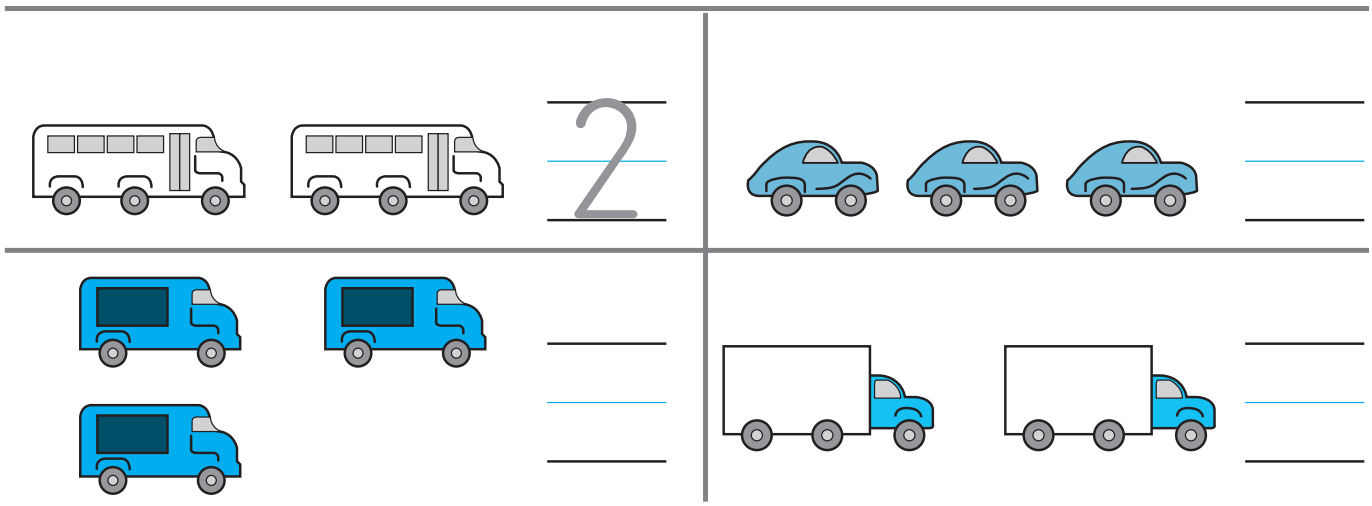

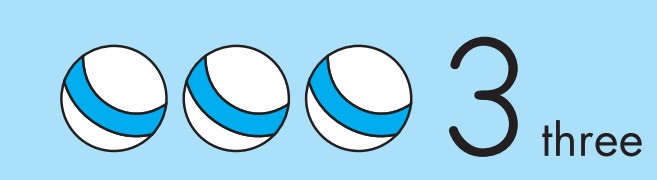

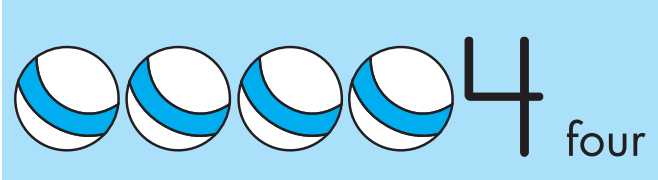

Color the groups with 4.

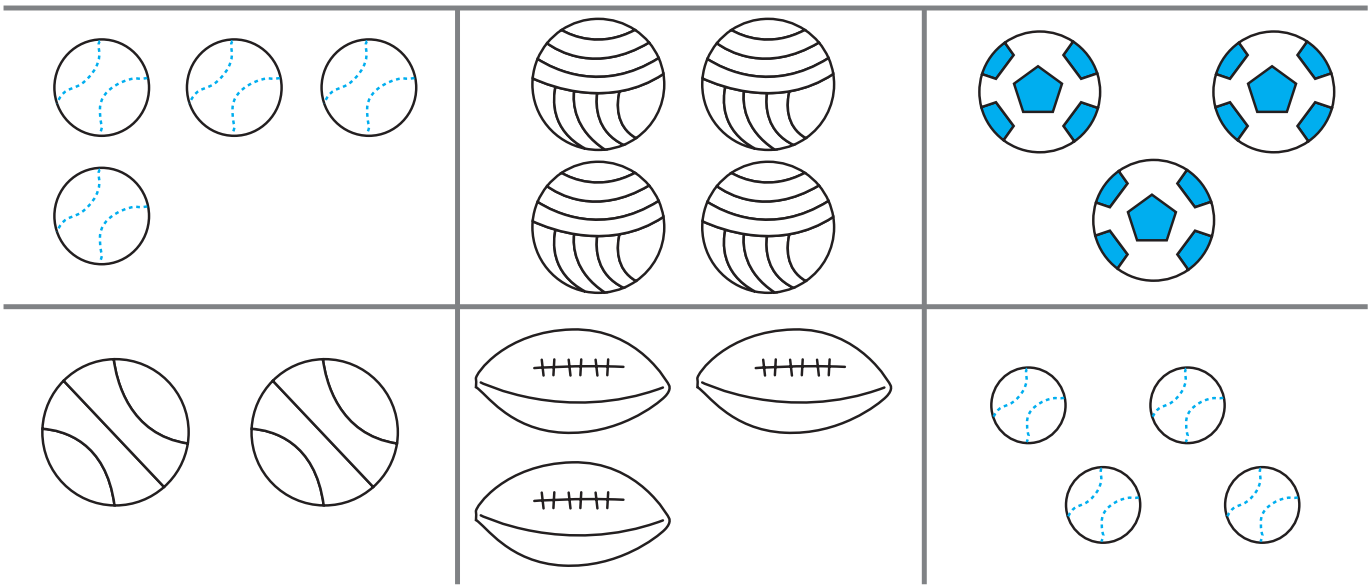

Draw faces to show how many.

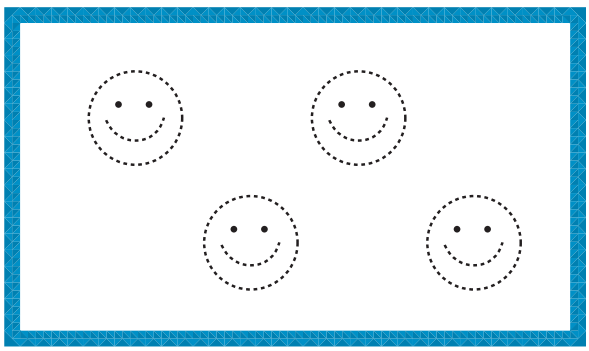

4

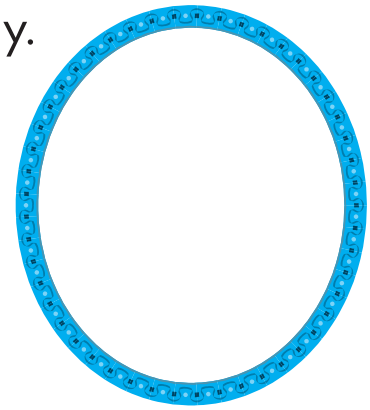

3

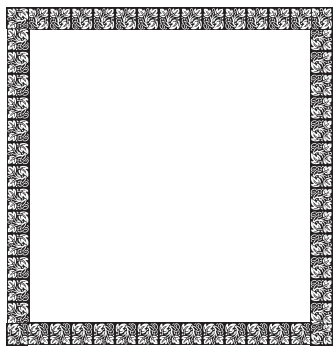

1

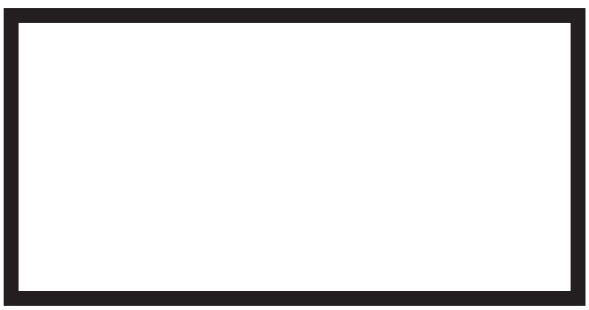

3

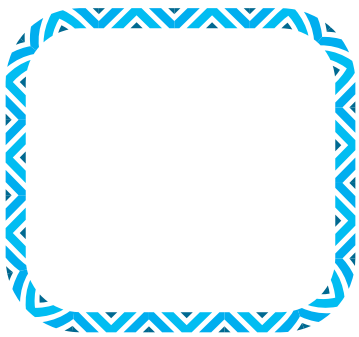

4

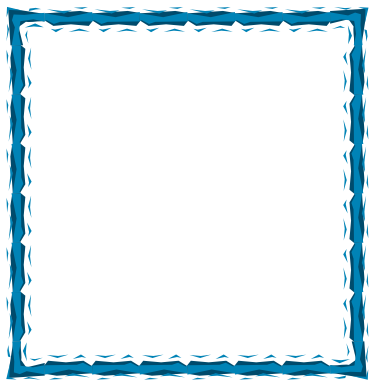

2